Fun Activities with Santa

KS1

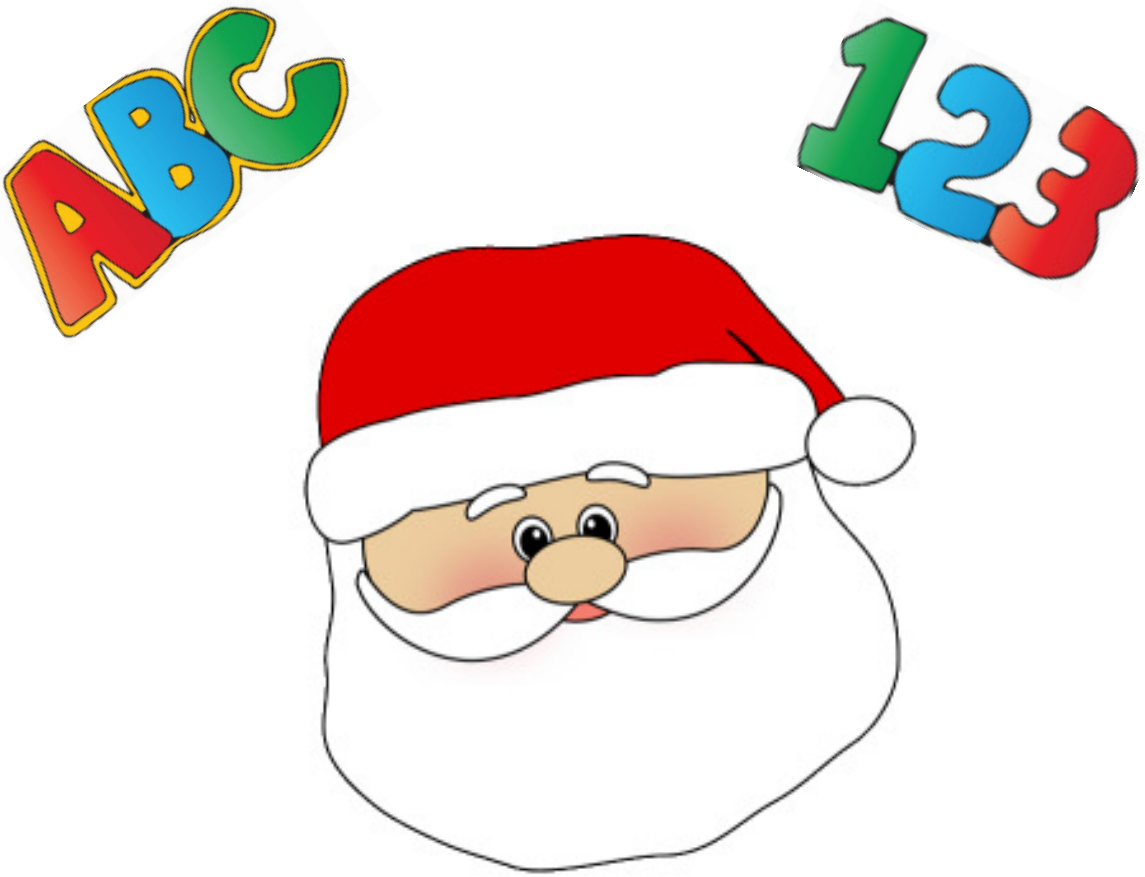

Name.....

Rudolf's Christmas Stocking

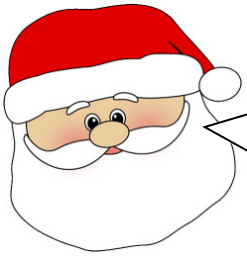

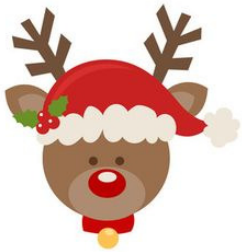

Read the information below about Rudolf. Can you tick four things you think he would really like to have in his Christmas stocking?

In winter, Rudolf's ears often feel very cold when he is pulling Santa's sleigh . In summer, the sun shines so brightly that Rudolf's eyes become quite sore. Although all the other reindeers' favourite foods are carrots and apples, Rudolf actually prefers parsnips and pears! When he is not at work, Rudolf enjoys playing rugby with his friends. He also enjoys cooking and reading. Rudolf does not like cars.

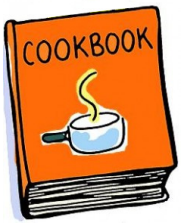

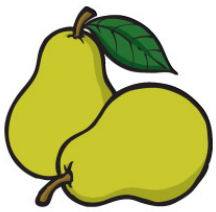

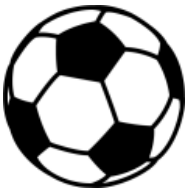

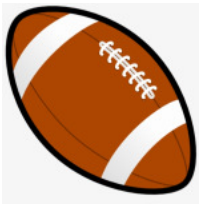

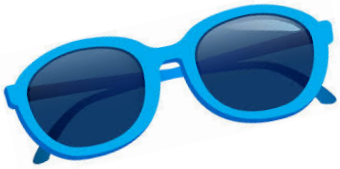

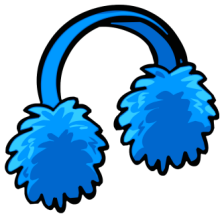

									9
								18	
								28	
								38	
						46	47		
80									
									99

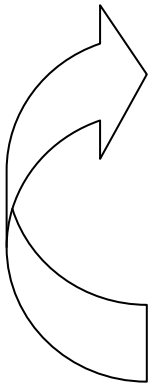

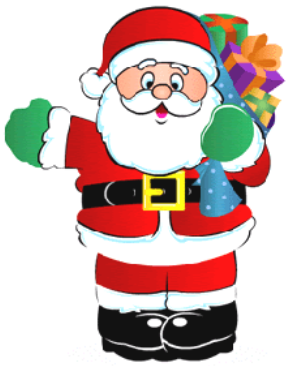

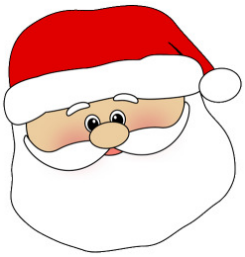

I can't climb the stairs with my sack of presents until all the correct missing numbers have been written in the squares. PLEASE HELP!

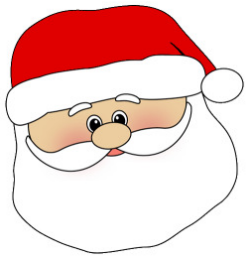

Mrs. Claus loves Chocolate logs but I am on a diet. I need to make a half size chocolate log but I can't work out how much of each ingredient I need to use. Please can you help me?

For the cake **For Santa's cake**

- 4 eggs →
- 100 grams of sugar →
- 120 grams of flour →
- 2 spoons of cocoa powder →

For the filling **For Santa's filling**

- 50 grams of butter →
- 140 grams of chocolate →
- 200 grams of icing sugar →
- 180 ml of double cream →

Oh dear, oh dear! I'm in such a tizzy. All of my reindeer's Christmas sacks have become muddled. Can you help me to work out who the sacks belong to and write the reindeer's names under their sacks ?

1. Rudolf's sack is 10 more than 9.	6. Comet's sack is 20 ÷ 2
2. Dasher's sack is 5 less than 29.	7. Cupid's sack is double 7
3. Dancer's sack is half of 100.	8. Donner's sack is 10 + 10 + 10 + 10
4. Prancer's sack is 2 + 3 + 10.	9. Blitzen's sack is 7 more than Rudolf's sack.
5. Vixen's sack is 5 x 5	

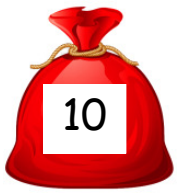	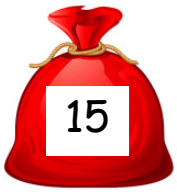	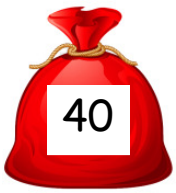
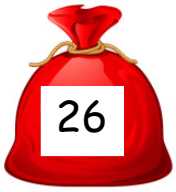	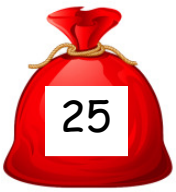	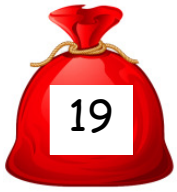
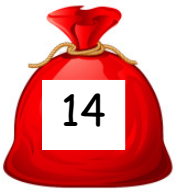	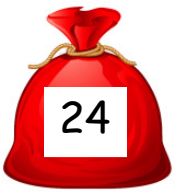	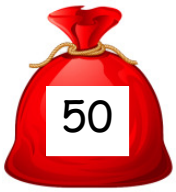

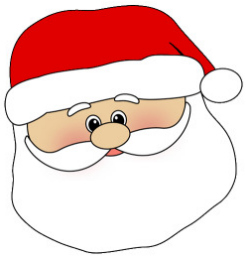

Donner, Blitzen and Dancer have been Christmas shopping. Donner spent exactly 20p, Blitzen spent exactly 25p and Dancer spent exactly 19p. Each reindeer bought two things. Can you work out what they bought?

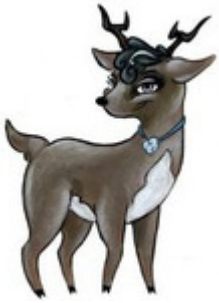

Donner

20p

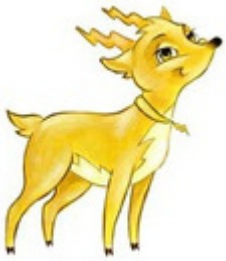

Blitzen

25p

Dancer

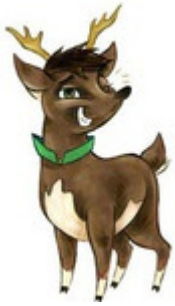

19p

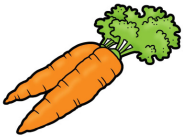

carrots: 9p

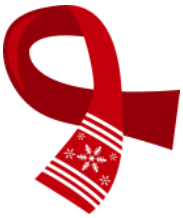

scarf: 12p

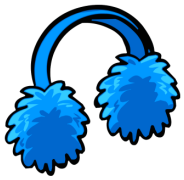

earmuffs: 8p

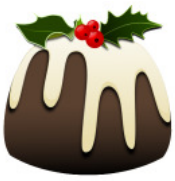

Christmas pudding: 5p

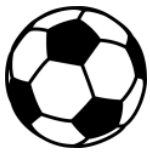

football: 10p

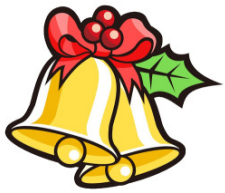

sleigh bells: 20p

Donner	Blitzen	Dancer

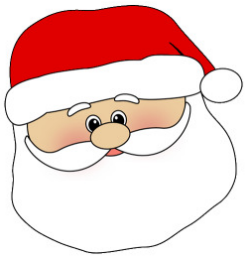

I have asked my elves to do a stock take and make a graph to show the results of the stock take. Can you help them?

First, count the toys and complete the chart.

footballs	
Barbie dolls	
toy cars	
Teddy bears	

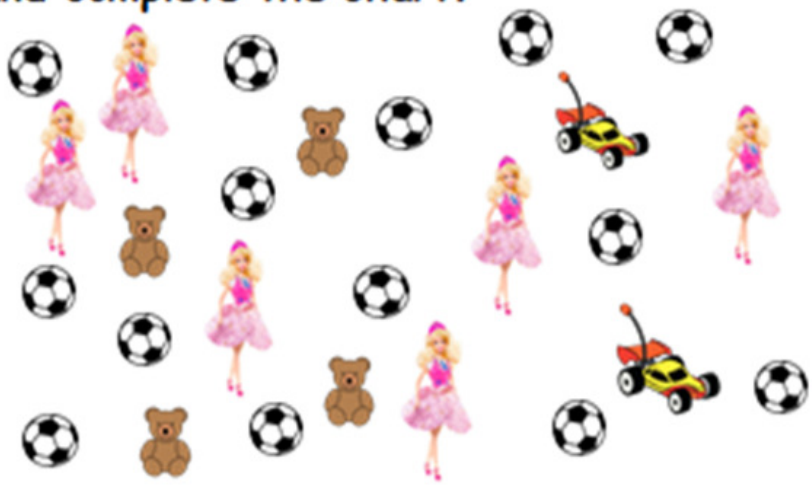

Next, colour the correct number of rectangles on the graph.

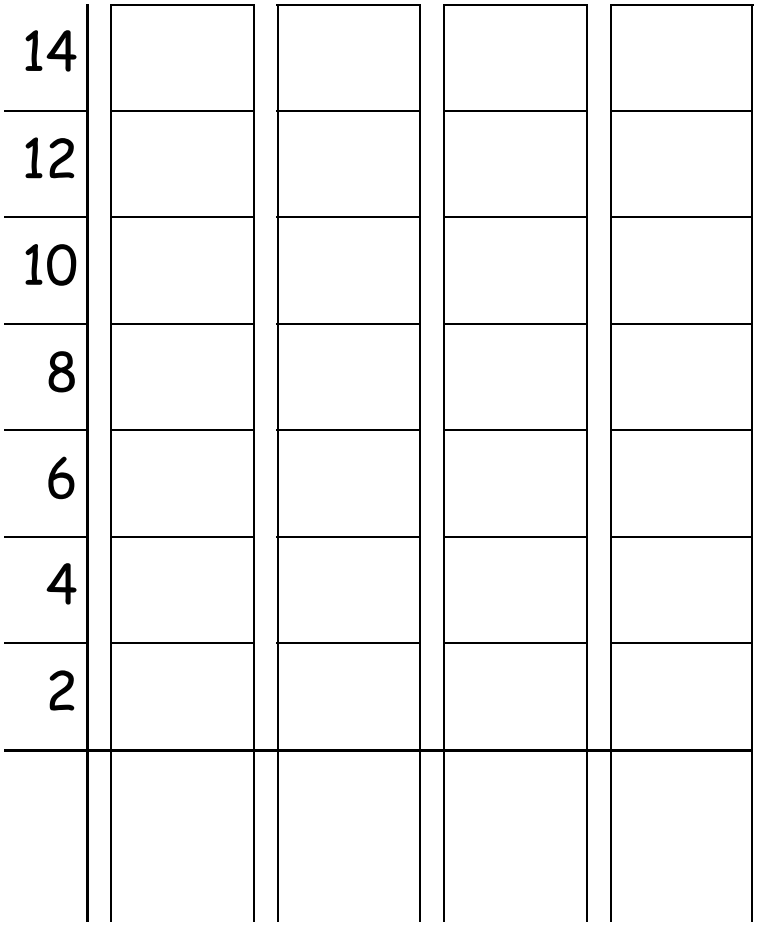

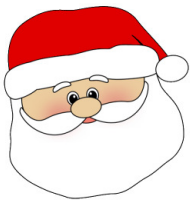

Finally, answer these questions:

A) Which toy is there least of?

B) How many toys are there altogether?

Read about my reindeer and answer the questions.

Reindeer	**What they are like**	**Skill**
Dasher	Cheerful	Singing
Dancer	Musical	Dancing
Prancer	Brave	Football
Vixen	Clever	Magic
Comet	Kind	Reading
Cupid	Lovable	Story telling
Donner	Jolly	Telling jokes
Rudolf	Shy	Cooking
Blitzen	Thoughtful	Hide and seek

1. Which 3 reindeer would most enjoy performing in a pantomime?

_____

_____

2. Which reindeer cooks Christmas Dinner for everyone?

_____

_____

1. Which of the reindeer might be good at baby sitting?

_____

_____

2. Which reindeer might be able to cheer you up?

_____

_____

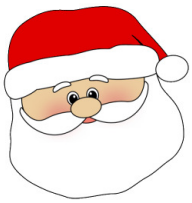

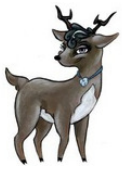

Can you help Donner to sort out the verbs and the nouns below?

Write the nouns in the Christmas pudding and the verbs in the Christmas stocking.

pudding

listening

dancing

laughing

wedding

running

stocking

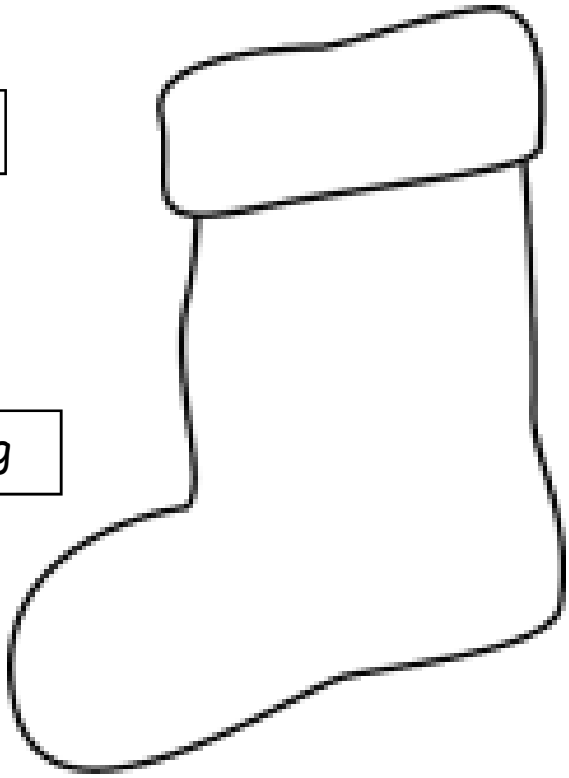

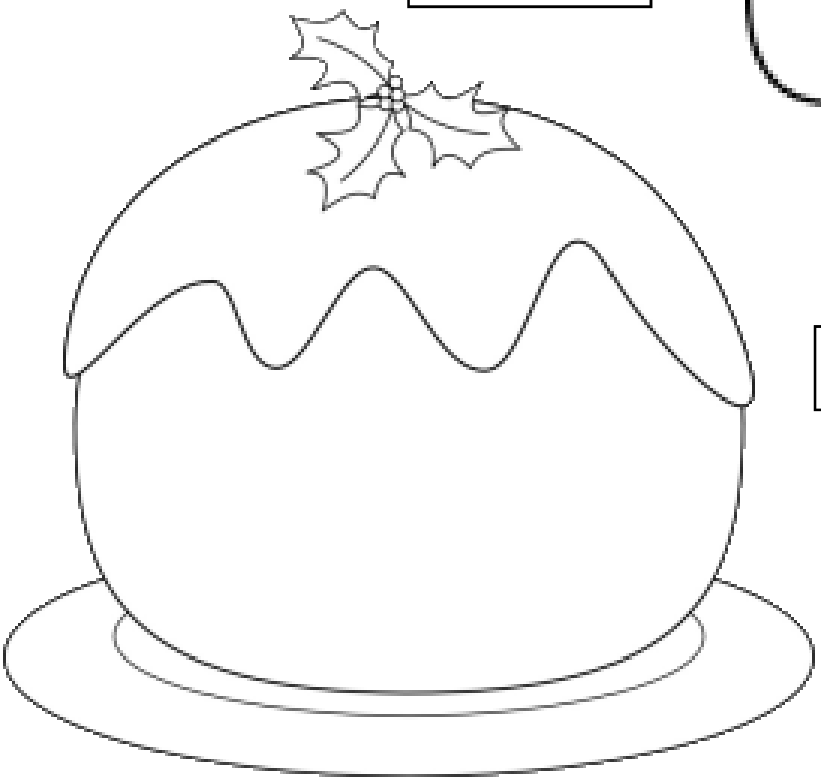

string

drinking

walking

cooking

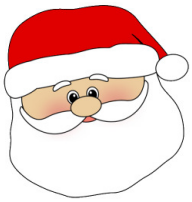

Oh dear! I'm afraid my sentences have become rather muddled. Please will you help me to rewrite them so that they make sense?

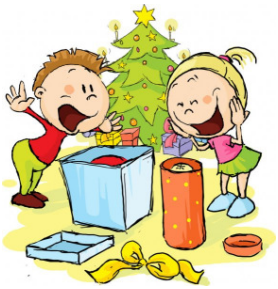	The presents are opening their children.

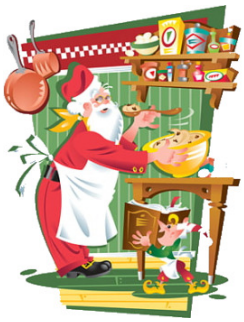	making pudding I Christmas am a.

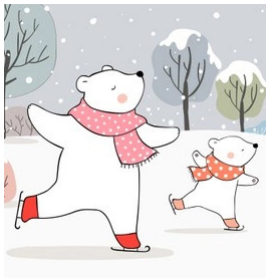	polar The skating bears on are ice.

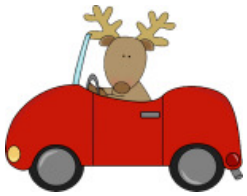	red The car reindeer driving is a.

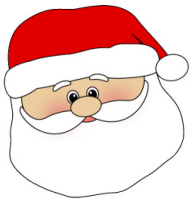

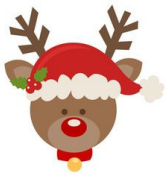

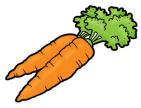

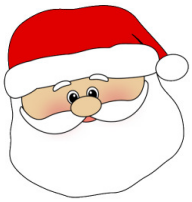

Rudolf is really struggling with his spelling.

Can you help him to choose the correct spellings for the words below.

carots		crackor	
Karrots		cracker	
carrots		craker	
donky		present	
donckey		prezant	
donkey		presant	
terkey		robbin	
turky		robin	
turkey		wrobbin	

Comet has just been to the shops to buy some mince pies. Unfortunately, Comet is not very good at working out how much "change" he should have been given. Can you help?

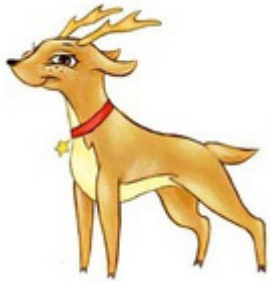

Comet gave the shopkeeper £1.00. The mince pies cost 78p

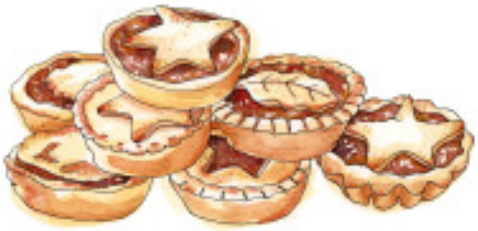

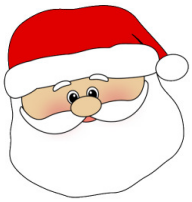

The shopkeeper gave Comet 25p in change.

Please can you check that Comet was given the correct amount of change? Show your working out in the space below.

Comet should have been given _____ in change.

Comet was/was not given the correct change.

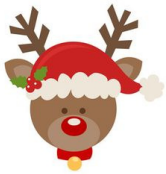

Here's a Christmas word search for you to enjoy. All the words included are things you might see in the North Pole

Q	S	S	N	O	W	G	O	O	S	E	I
A	R	C	T	I	C	F	O	X	X	M	W
A	R	C	T	I	C	W	O	L	F	O	A
I	C	R	E	I	N	D	E	E	R	O	L
V	S	Q	U	I	R	R	E	L	G	S	R
L	E	M	M	I	N	G	I	E	S	E	U
H	G	W	O	L	V	E	R	I	N	E	S
R	P	O	L	A	R	B	E	A	R	O	B

REINDEER	SQUIRREL
SEAL	ARCTIC WOLF
LEMMING	WOLVERINE
SNOW GOOSE	WALRUS
POLAR BEAR	MOOSE
ARCTIC FOX	SNOWY OWL

Fun Activities with Santa

KS1

Answers

Page 2

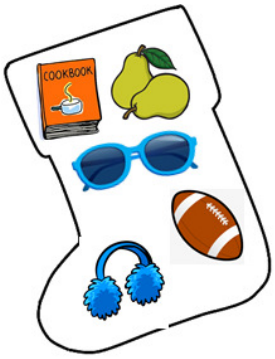

Page 3

								8	9
								18	19
						26	27	28	29
						36	37	38	39
				44	45	46	47	48	49
				54	55	56	57	58	59
		62	63	64	65	66	67	68	69
		72	73	74	75	76	77	78	79
80	81	82	83	84	85	86	87	88	89
90	91	92	93	94	95	96	97	98	99

Page 4

For the cake → **For Santa's cake**

- 4 eggs → 2 eggs
- 100 grams of sugar → 50 grams of sugar
- 120 grams of flour → 60 grams of flour
- 2 spoons of cocoa powder → 1 spoon of cocoa powder

For the filling → **For Santa's filling**

- 50 grams of butter → 25 grams of butter
- 140 grams of chocolate → 70 grams of chocolate
- 200 grams of icing sugar → 100 grams of icing sugar
- 180 ml of double cream → 90 ml of double cream

Page 5

10 Comet	15 Prancer	40 Donner
26 Blitzen	25 Vixen	19 Rudolf
14 Cupid	24 Dasher	50 Dancer

Page 6

Donner	Blitzen	Dancer
Scarf	Sleigh Bells	Carrots
Earmuffs	Christmas Pudding	Football

Page 7

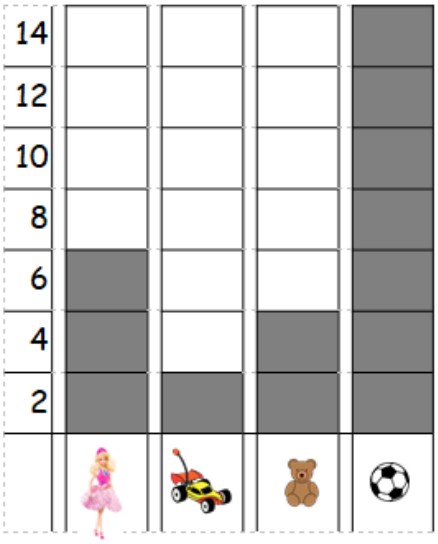

footballs	14
Barbie dolls	6
toy cars	2
Teddy bears	4

A) CARS

B) 26

Page 8

1. Which 3 reindeer would most enjoy performing in a pantomime?

Dasher, Vixen, Dancer, Donner,

Cupid.

2. Which reindeer cooks Christmas Dinner for everyone?

Rudolf

1. Which of the reindeer might be good at baby sitting?

Cupid, Donner.

2. Which reindeer might be able to cheer you up?

Donner

Page 8 answers are open for discussion with the children.

Page 9

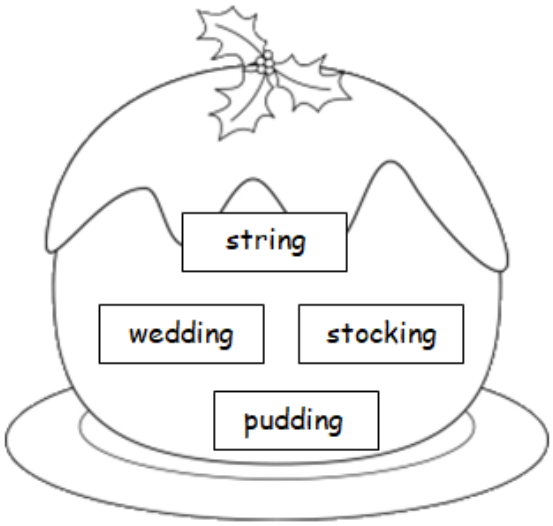

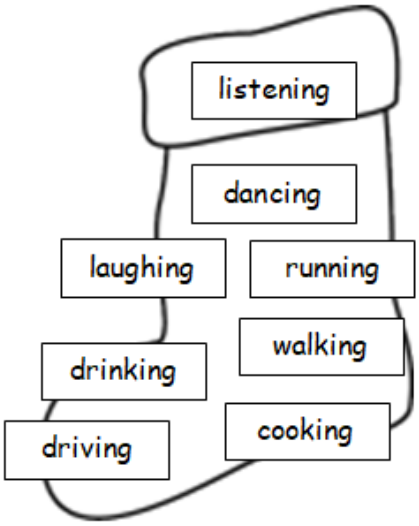

Page 10

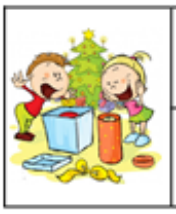

The presents are opening their children.

The children are opening their presents.

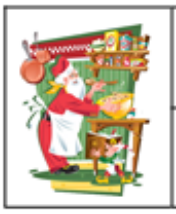

making pudding I Christmas am a.

I am making a Christmas pudding.

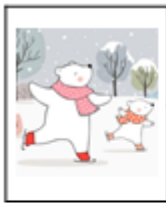

polar The skating bears on are ice.

The polar bears are skating on ice.

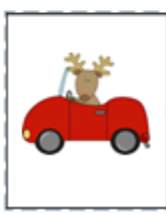

red The car reindeer driving is a.

The reindeer is driving a car.

Page 11

carots	
Karrots	
carrots	√
donky	
donckey	
donkey	√
terkey	
turky	
turkey	√

crackor	
cracker	√
craker	
present	√
prezant	
presant	
robbin	
robin	√
wrobbin	

Page 12

Show your working out in the space below.

A range of possibilities.

Comet should have been given 22p in change.
Comet ~~was~~/was not given the correct change.

Page 13

.	.	S	N	O	W	G	O	O	S	E	.
A	R	C	T	I	C	F	O	X	.	M	W
A	R	C	T	I	C	W	O	L	F	O	A
.	.	R	E	I	N	D	E	E	R	O	L
.	S	Q	U	I	R	R	E	L	.	S	R
L	E	M	M	I	N	G	.	.	.	E	U
.	.	W	O	L	V	E	R	I	N	E	S
.	P	O	L	A	R	B	E	A	R	.	.